17331

16117

3 Hours / 100 Marks Seat No. | | | | | | | | |

Instructions : (1) All Questions are *compulsory*.

(2) Answer each next main Question on a new page.

(3) Illustrate your answers with neat sketches wherever necessary.

(4) Figures to the right indicate full marks.

(5) Assume suitable data, if necessary.

(6) Use of Non-programmable Electronic Pocket Calculator is permissible.

(7) Mobile Phone, Pager and any other Electronic Communication devices are not permissible in Examination Hall.

Marks

1. (A) Attempt any SIX from the following : 12

(a) State Ohm's law with equation.

(b) State Kirchoff's current law with an example.

(c) Write formula for conversion of star to delta conversion.

(d) State Faraday's law of electromagnetic induction.

(e) Compare between statically & dynamically induced emf. (any two points)

(f) Write the relation between

(i) phase and line current

(ii) phase and line voltage for star and delta connection.

(g) Classify fuses and also draw the characteristics of fuse.

(h) Explain need of earthing.

(B) Attempt any TWO from the following : 8

(a) Compare auto transformer with two winding transformer.

(b) Explain principle of working of induction motor (single phase) with its operation.

(c) Explain pipe earthing with neat diagram.

2. Attempt any FOUR from the following : 16

(a) Compare series and parallel circuit with four points.

(b)

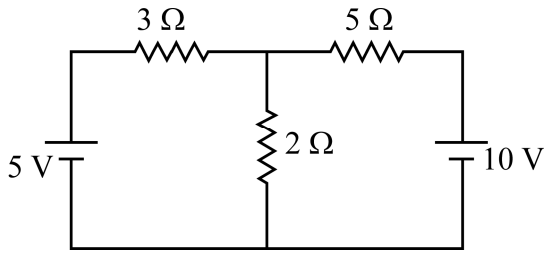

Figure-1

(c) Simplify given circuit using star-delta conversion and find resistance across AB (fig. 2)

Find current through 2 Ω resistor using mesh loop. (fig. 1)

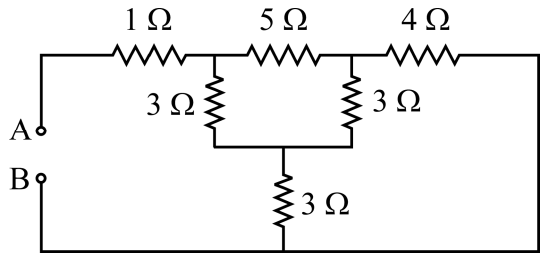

Figure-2

(d) Draw phasor representation for

(i) In phase current

(ii) Lagging current

(iii) Leading current with respect to sinusoidal voltage. Define phase difference.

(e) Define power triangle with active, reactive and apparent power formulas.

(f) Explain measurement of single phase power measurement using dynamometer type wattmeter.

3. Attempt any FOUR from the following : 16

(a) Draw (i) Waveform of voltage and current for AC circuits containing

(i) resistance only

(ii) capacitance only

(iii) inductance only

(iv) capacitance and resistance

(b) Sinusoidal waveform completes a cycle within 0.02 sec time period. Find cycles completed in 1 minute and frequency of AC supply.

(c) Define RMS value and Average value.

(d) Explain dynamically induced emf with its diagram. Write applications of dynamically induced emf.

(e) A capacitor of 100 μf is connected across a 200 V, 50 Hz single phase supply. Calculate : (i) the reactance of the capacitor, (ii) rms value of current and (iii) the maximum current.

(f) Explain power factor with its significance.

4. Attempt any FOUR from the following : 16

(a)

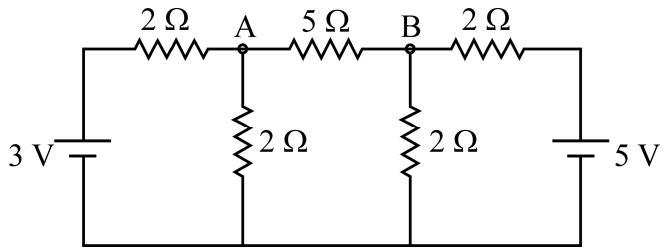

Figure-3

Simplify following circuit using node voltage method and find out voltage across 5 Ω resistor. (fig. 3)

(b) Compare electric circuit and magnetic circuit.

(c) Explain RLC series circuit and series resonance with phasor diagram.

(d) How reactive power can be minimized in inductive circuit to make unity power factor ?

(e) Explain working principle of shaded pole motor.

(f) Explain construction and working principle of transformer.

5. Attempt any FOUR from the following : 16

(a) A capacitor of 10 μP is connected across a 200 V 25 Hz single phase supply. Calculate : (i) the reactance of capacitor (ii) rms value of current (iii) maximum current (iv) maximum power for one complete cycle.

(b) State advantages of three phase circuits over single phase circuits.

(c) Define phase sequence in 3 ϕ supply with waveform. What is correct phase sequence ?

(d) Define :

(i) Balanced load

(ii) Balanced supply

(iii) Unbalanced load

(iv) Unbalanced supply

(e) Explain : "How current in 3 ϕ load can be limit using different connections".

(f) Compare autotransformer with two winding transformer (any four points)

6. Attempt any FOUR from the following : 16

(a) A 3 ϕ 200 kW, 50 Hz, delta connected induction motor is supplied from 3 phase 440 V, 50 Hz ac supply. The efficiency and p.f. is 91% & 0.86 respectively. Calculate : (i) current in each phase (ii) the line current (iii) active and reactive components of phase current (iv) phasor diagram.

(b) Explain RLC series resonance with frequency and current, voltage characteristics.

(c) Show that the power intake by a three phase circuit can be measured by two wattmeters connected properly in the circuit.

(d) Explain working of universal motor. State its applications.

(e) Classify transformer w.r.t. (1) voltage level (2) construction (3) supply used (4) applications.

(f) (i) Classify fuses

(ii) Compare fuse and MCB
